Solve each problem.

1)

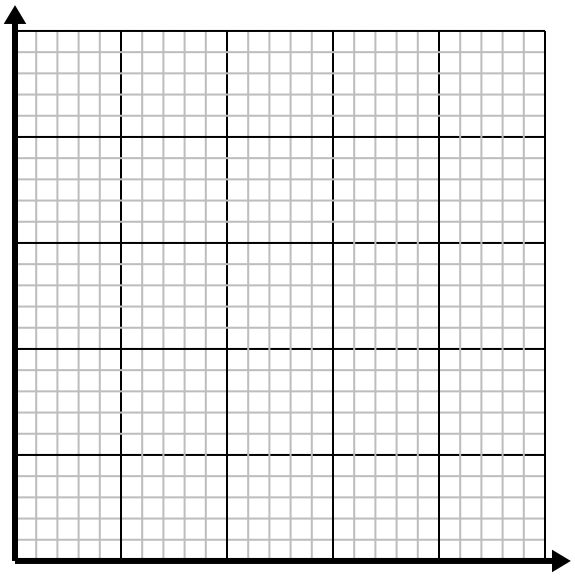

Every hour George walks 4 miles.
Create a table showing the miles travelled over the course of 5 hours, then plot the values on the coordinate plane.

2)

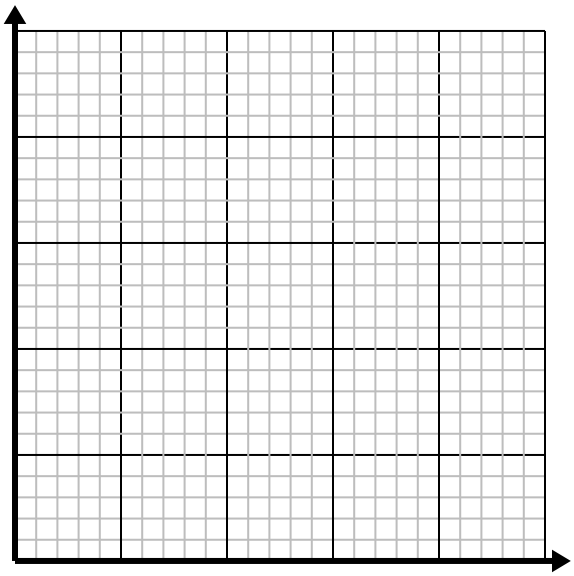

For every enemy defeated 2 points are earned.
Create a table showing the points earned for destroying up to 5 enemies, then plot the values on the coordinate plane.

3)

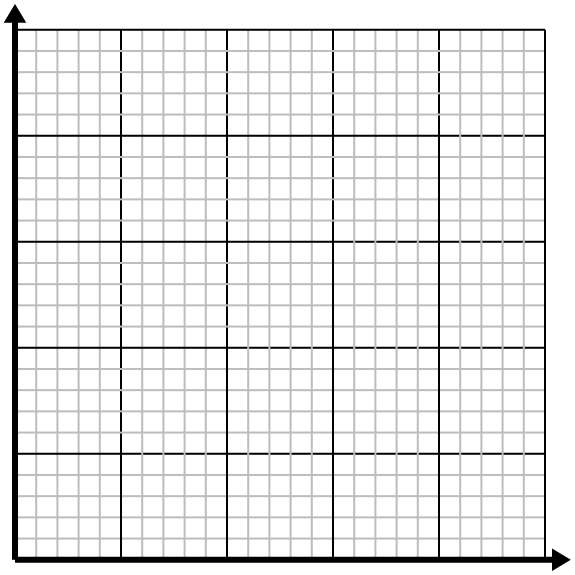

For every cup of flour 5 batches of cookies can be made.
Create a table showing the batches of cookies that can be made with up to 5 cups of flour, then plot the values on the coordinate plane.

4)

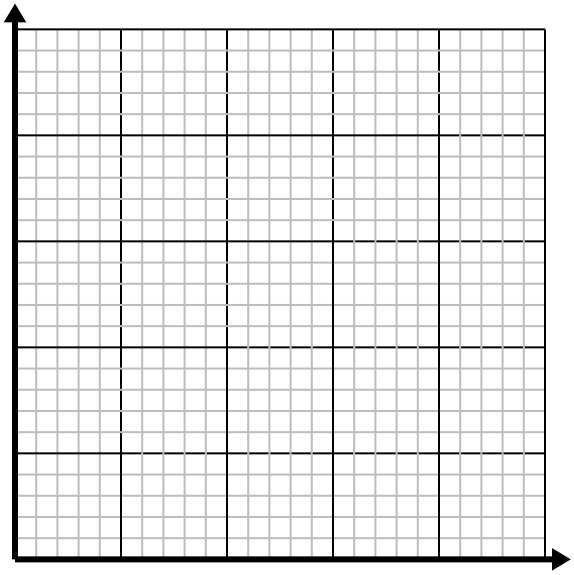

For every shirts made 6 buttons are used.
Create a table showing the buttons needed for making up to 5 shirts, then plot the values on the coordinate plane.

1-4	75	50	25	0

Solve each problem.

1)

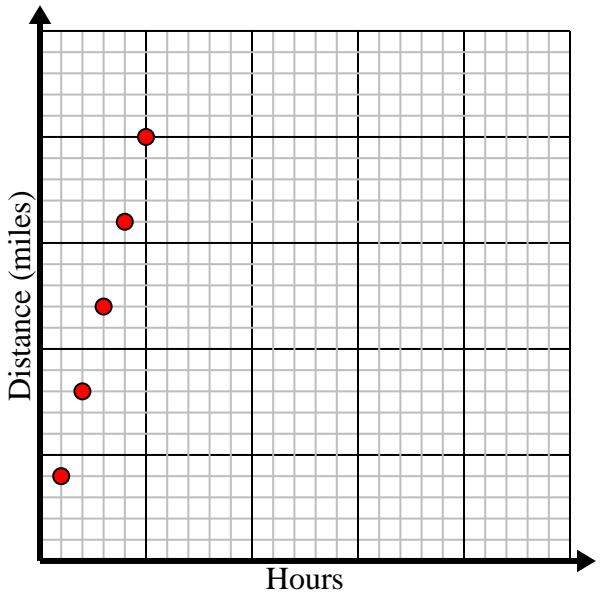

Every hour George walks 4 miles.

Create a table showing the miles travelled over the course of 5 hours, then plot the values on the coordinate plane.

Hours	1	2	3	4	5
Distance (miles)	4	8	12	16	20

2)

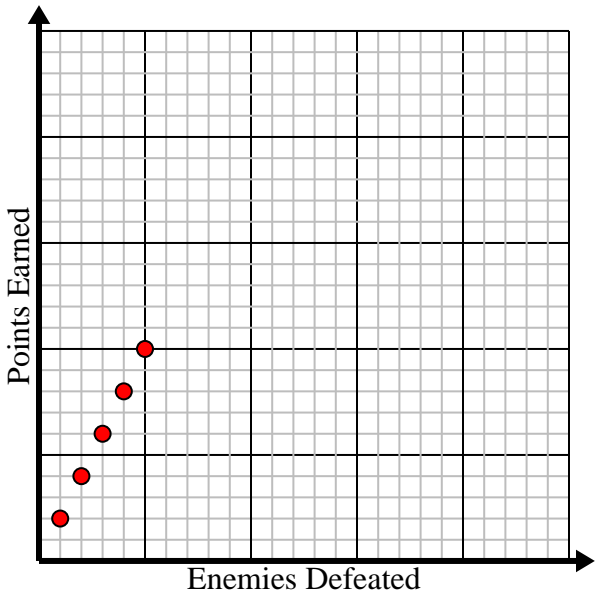

For every enemy defeated 2 points are earned.

Create a table showing the points earned for destroying up to 5 enemies, then plot the values on the coordinate plane.

Enemies Defeated	1	2	3	4	5
Points Earned	2	4	6	8	10

3)

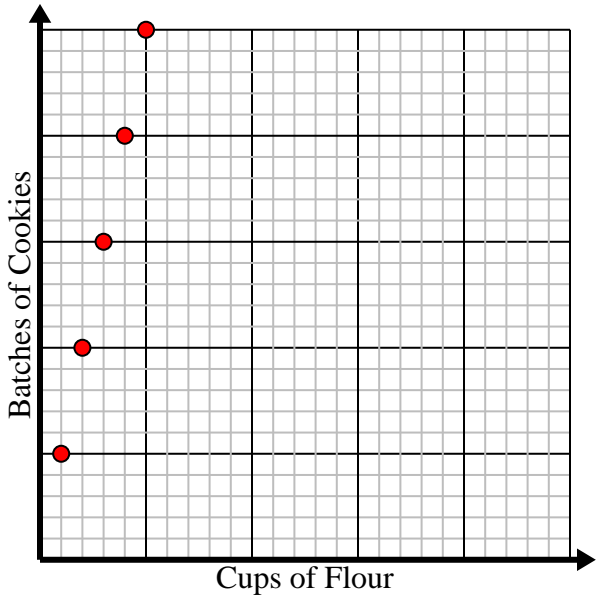

For every cup of flour 5 batches of cookies can be made.

Create a table showing the batches of cookies that can be made with up to 5 cups of flour, then plot the values on the coordinate plane.

Cups of Flour	1	2	3	4	5
Batches of Cookies	5	10	15	20	25

4)

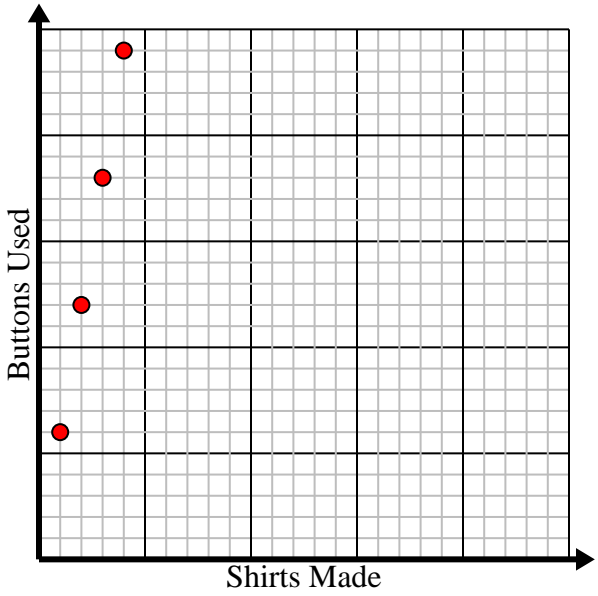

For every shirts made 6 buttons are used.

Create a table showing the buttons needed for making up to 5 shirts, then plot the values on the coordinate plane.

Shirts Made	1	2	3	4	5
Buttons Used	6	12	18	24	30

1-4	75	50	25	0